Classification

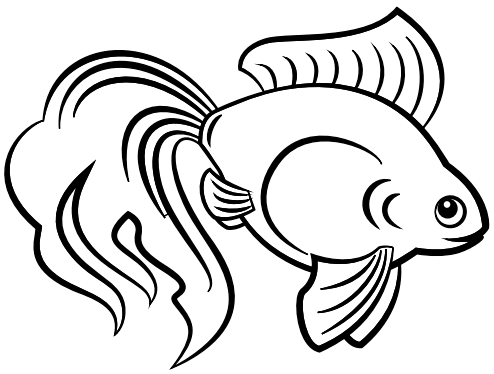

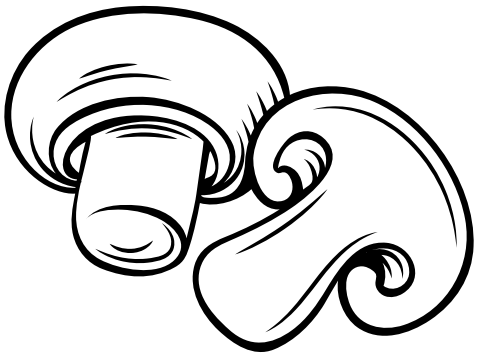

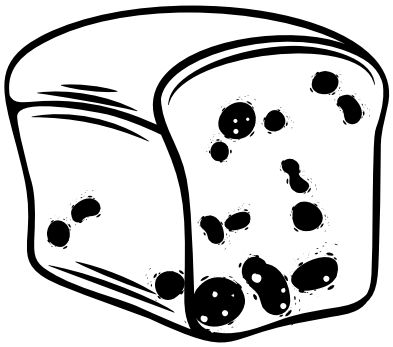

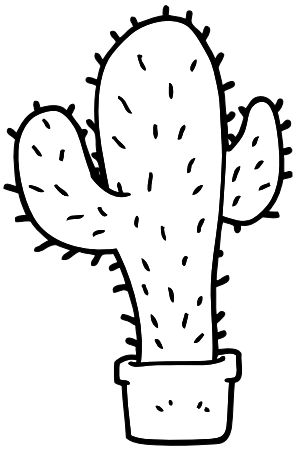

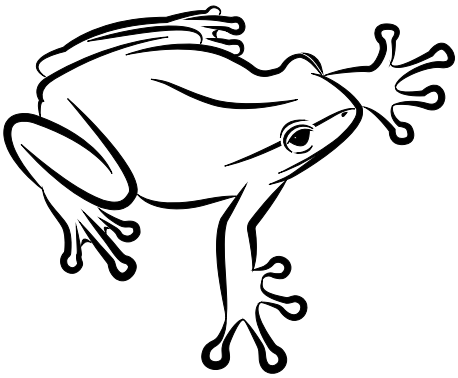

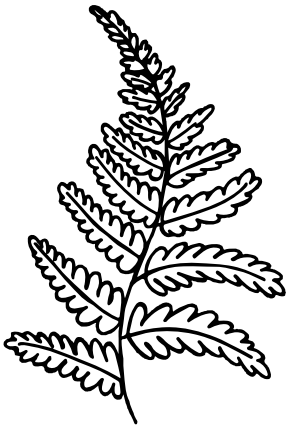

This resource has been developed by:

Primary Industries Education Foundation Australia | www.primezone.edu.au primezone The place for all your food and fibre resources | AMGA Australian Mushroom Growers' Assoc. | Australian MUSHROOMS | Hort Innovation Strategic levy investment | MUSHROOM FUND

Classification (continued)

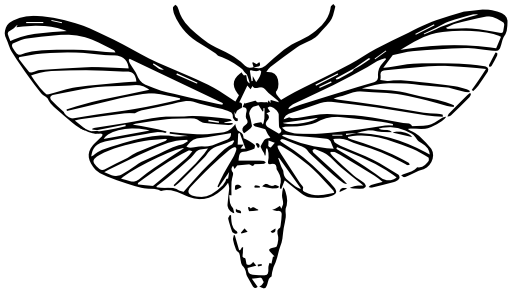

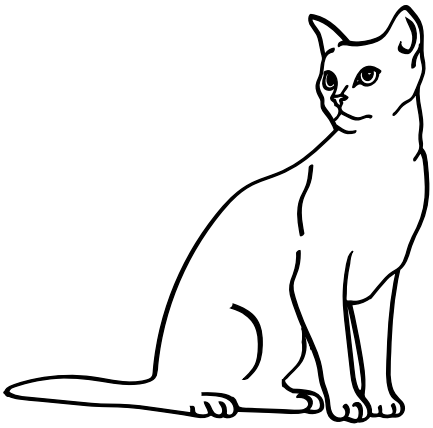

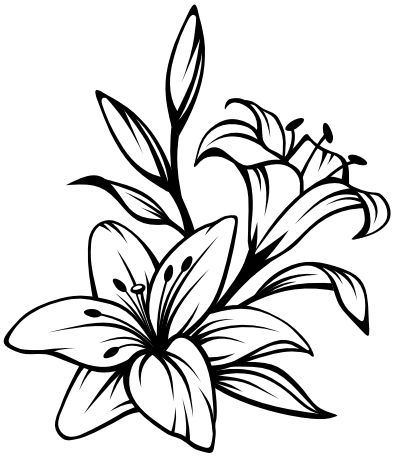

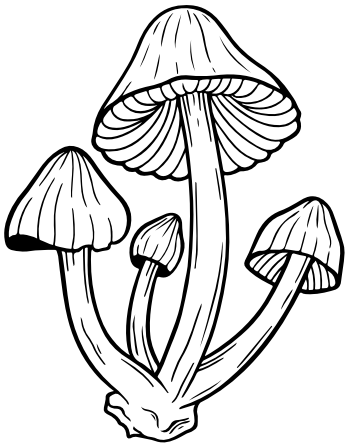

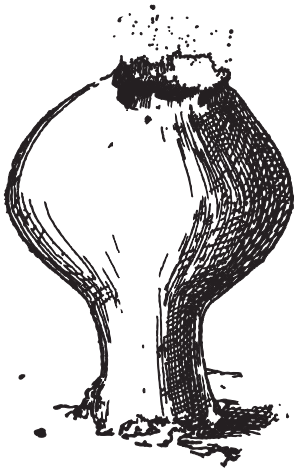

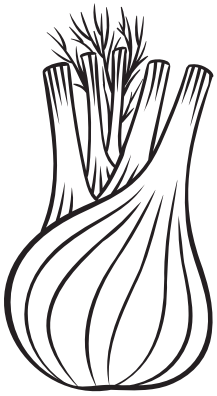

This resource has been developed by:

Primary Industries Education Foundation Australia | www.primezone.edu.au primezone The place for all your food and fibre resources | AMGA Australian Mushroom Growers' Assoc. | Australian MUSHROOMS | Hort Innovation Strategic levy investment | MUSHROOM FUND

Classification (continued)

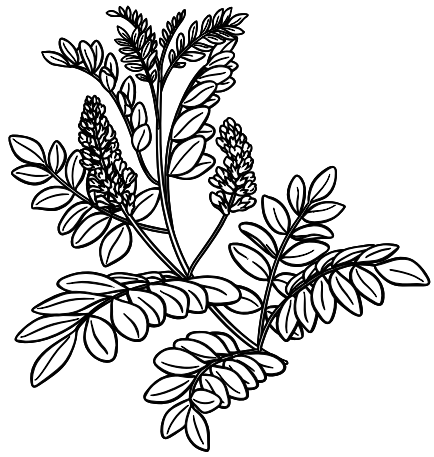

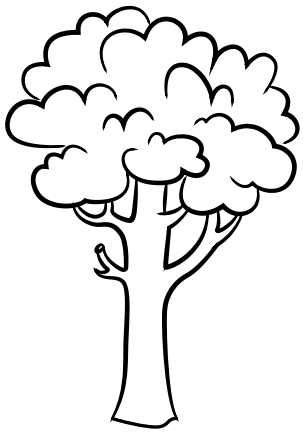

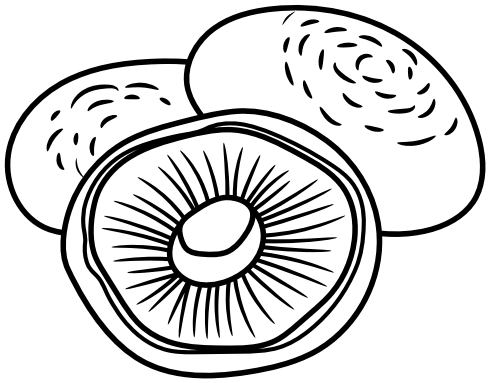

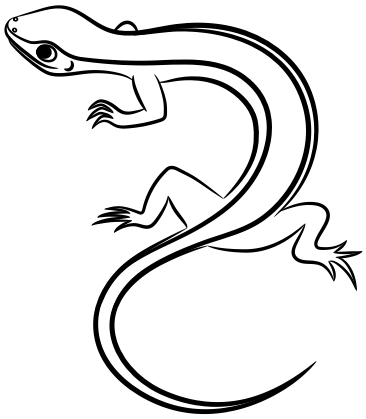

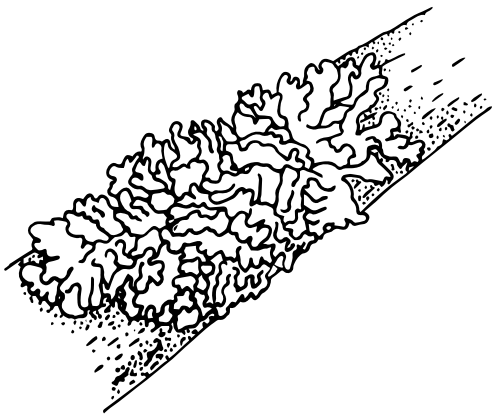

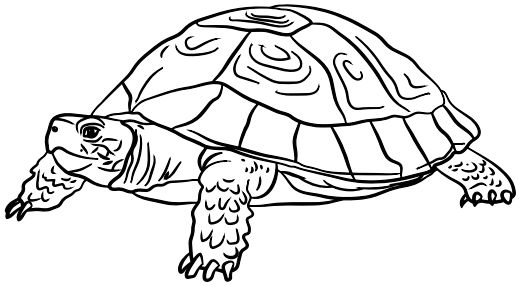

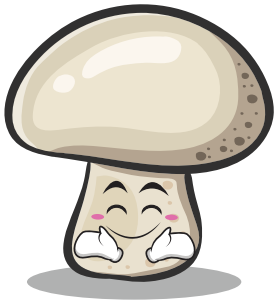

This resource has been developed by:

Primary Industries Education Foundation Australia | www.primezone.edu.au primezone The place for all your food and fibre resources | AMGA Australian Mushroom Growers' Assoc. | Australian MUSHROOMS | Hort Innovation Strategic levy investment | MUSHROOM FUND

Animal, Plant, and Fungi Kingdoms

Scan the QR code or click on the link to learn about the Animal, Plant, and Fungi Kingdoms.

- **Kingdoms of Life – Animals, Plants, Fungi, Protoctists, Bacteria and Viruses https://www.youtube.com/watch?v=Xzy4Ze93G3g&t=110s**

Summarise the features of the animal, plant, and fungi kingdoms and use the Venn diagram (on the following page) to display common and unique features.

Animal kingdom features

Plant kingdom features

Fungi kingdom features

This resource has been developed by:

Primary Industries Education Foundation Australia | www.primezone.edu.au primezone The place for all your food and fibre resources | AMGA Australian Mushroom Growers' Assoc. | Australian MUSHROOMS | Hort Innovation Strategic levy investment | MUSHROOM FUND

Animal, Plant, and Fungi Kingdoms (continued)

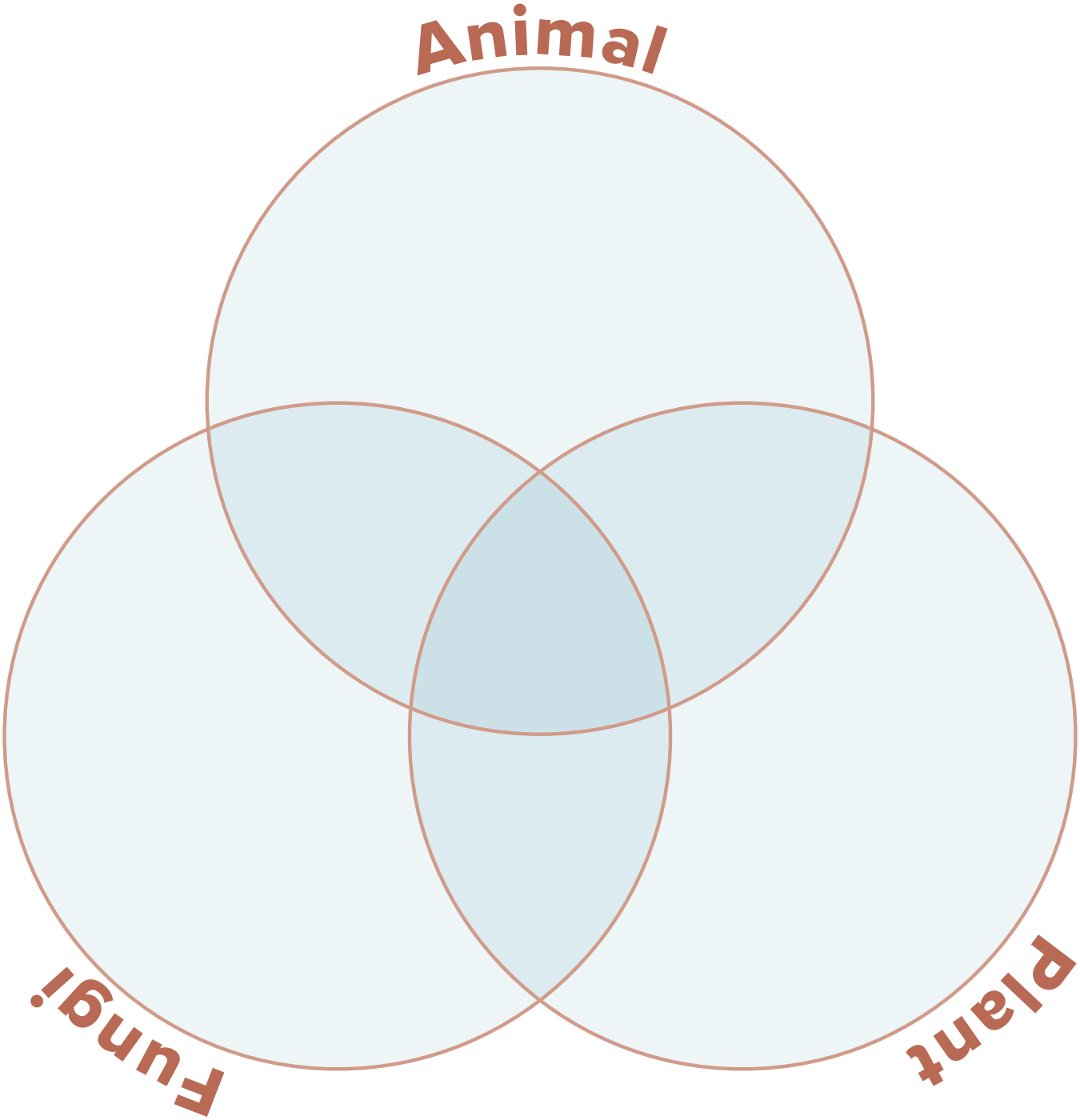

This resource has been developed by:

Primary Industries Education Foundation Australia | www.primezone.edu.au primezone The place for all your food and fibre resources | AMGA Australian Mushroom Growers' Assoc. | Australian MUSHROOMS | Hort Innovation Strategic levy investment | MUSHROOM FUND

Mushroom Classification

Research the scientific names of the following mushrooms.

	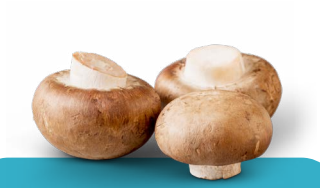 Swiss brown	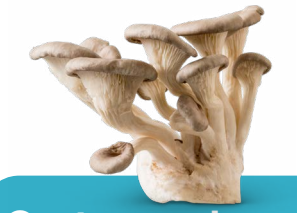 Oyster mushroom	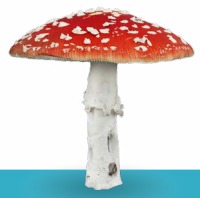 Fly agaric
Kingdom			
Phylum			
Class			
Order			
Family			
Genus			
Species			

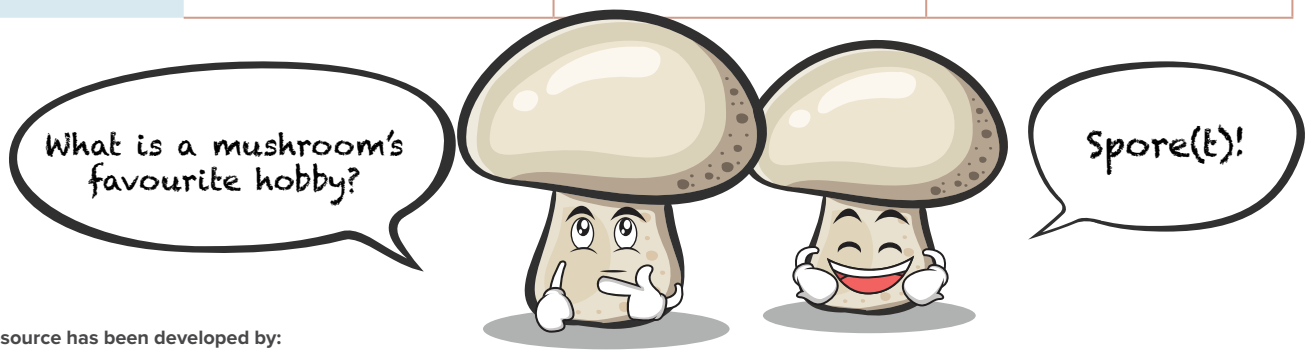

This resource has been developed by:

Primary Industries Education Foundation Australia | www.primezone.edu.au primezone The place for all your food and fibre resources | AMGA Australian Mushroom Growers' Assoc. | Australian MUSHROOMS | Hort Innovation Strategic levy investment | MUSHROOM FUND

Animal, Plant, and Fungal Cell Anatomy

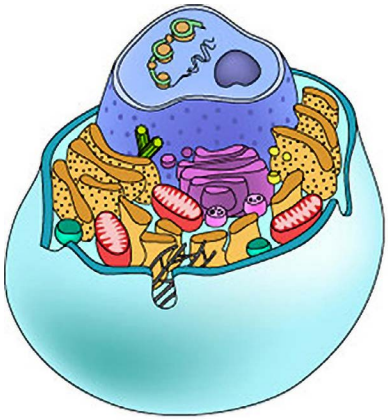

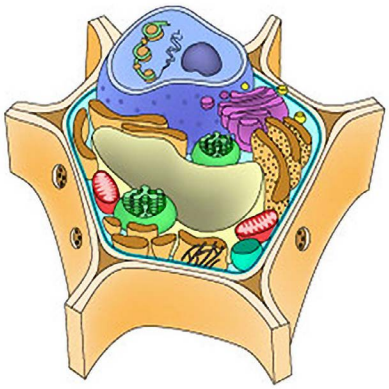

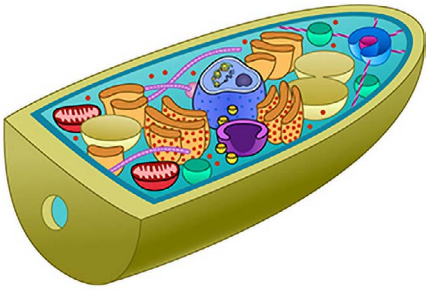

Use the cell anatomy viewer to note some of the common and unique features of animal, plant, and fungal cells.

Cell Anatomy Viewer https://askabiologist.asu.edu/cell-viewer-game/play.html

	Organelle	Features
Animal	Nucleus	
	Cell membrane	
	Mitochondria	
Plant	Nucleus	
	Cell membrane	
	Mitochondria	
Fungal	Nucleus	
	Cell membrane	
	Mitochondria	

This resource has been developed by:

Primary Industries Education Foundation Australia | www.primezone.edu.au primezone The place for all your food and fibre resources | AMGA Australian Mushroom Growers' Assoc. | Australian MUSHROOMS | Hort Innovation Strategic levy investment | MUSHROOM FUND

Modelling the Life Cycle of *Agaricus bisporus*

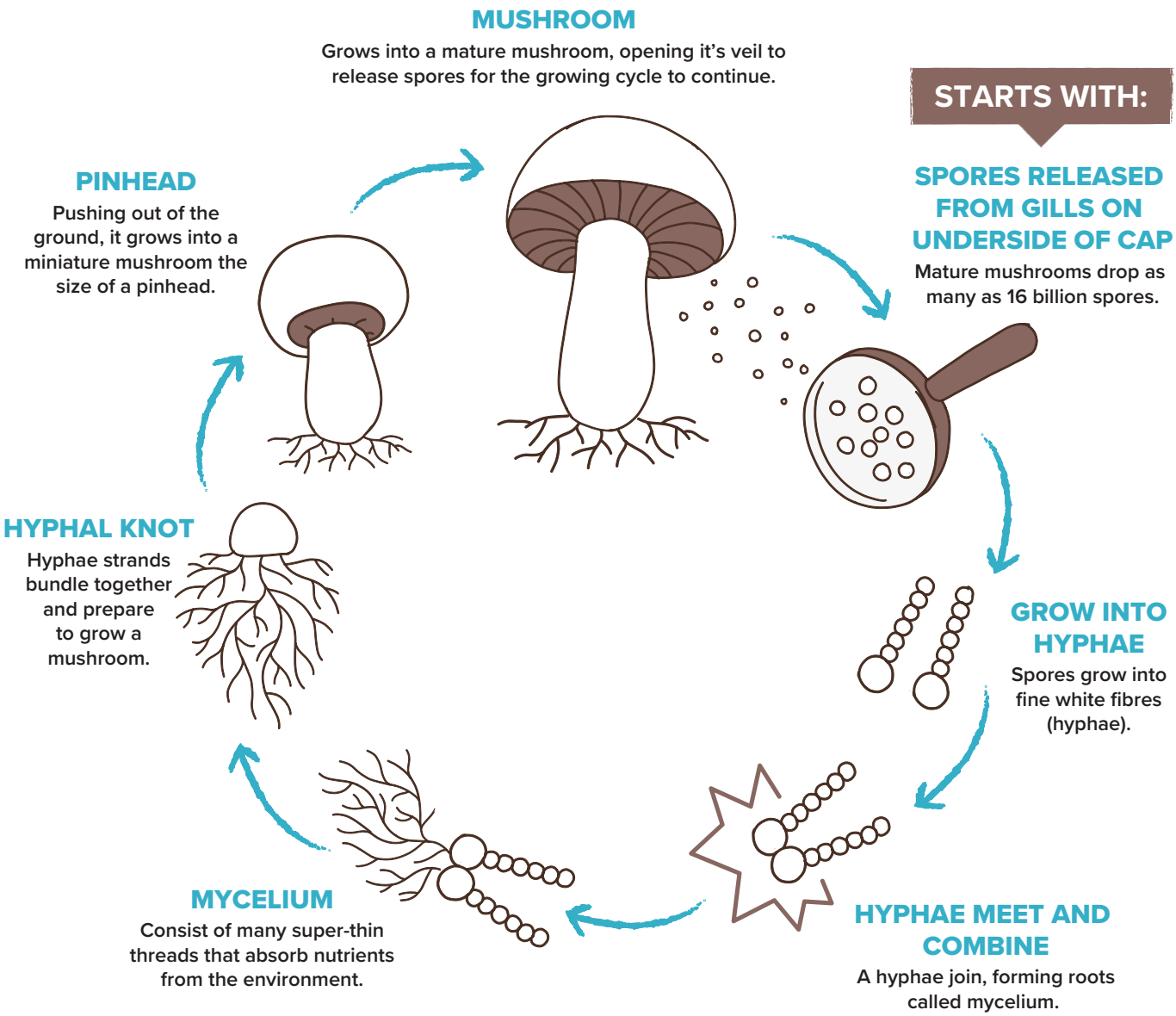

This resource has been developed by:

Primary Industries Education Foundation Australia | www.primezone.edu.au primezone The place for all your food and fibre resources | AMGA Australian Mushroom Growers' Assoc. | Australian MUSHROOMS | Hort Innovation Strategic levy investment | MUSHROOM FUND

Creating a Life Cycle of *Agaricus bisporus*

Collect the following materials:

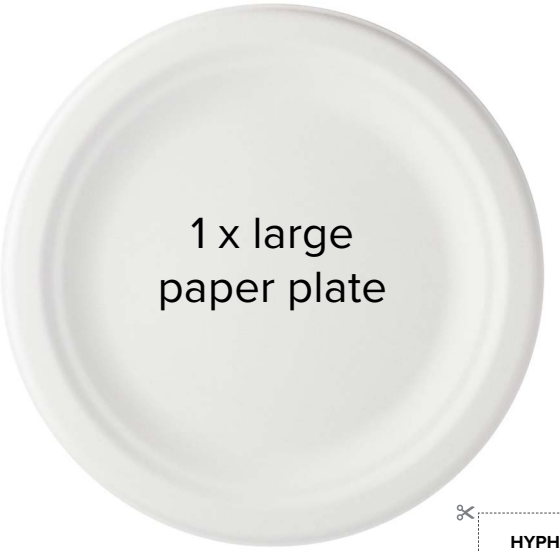

1 x large paper plate

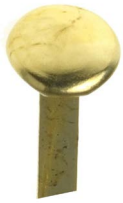

1 x metal pin/fastener

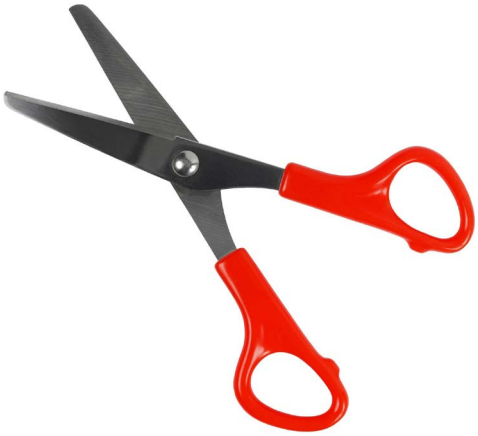

1 x scissors

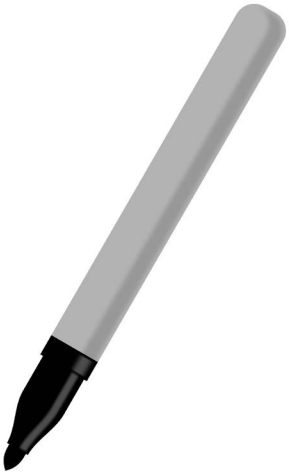

1 x marker pen

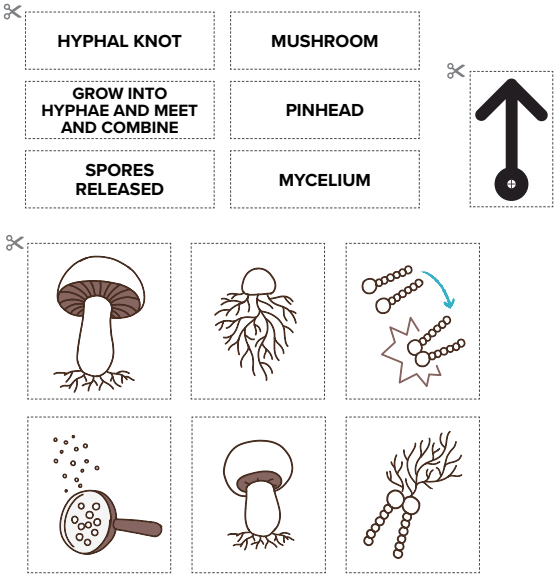

1 x template (see following page)

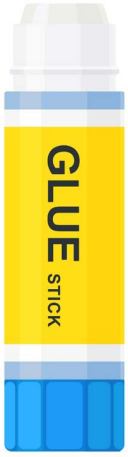

1 x glue stick

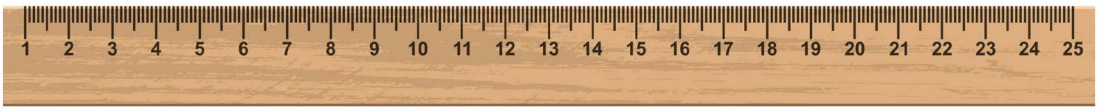

1 x ruler

This resource has been developed by:

Primary Industries Education Foundation Australia | www.primezone.edu.au primezone The place for all your food and fibre resources | AMGA Australian Mushroom Growers' Assoc. | Australian MUSHROOMS | Hort Innovation Strategic levy investment | MUSHROOM FUND

Creating a Life Cycle of *Agaricus bisporus* (continued)

Template:

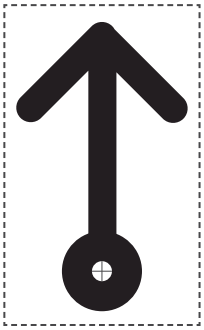

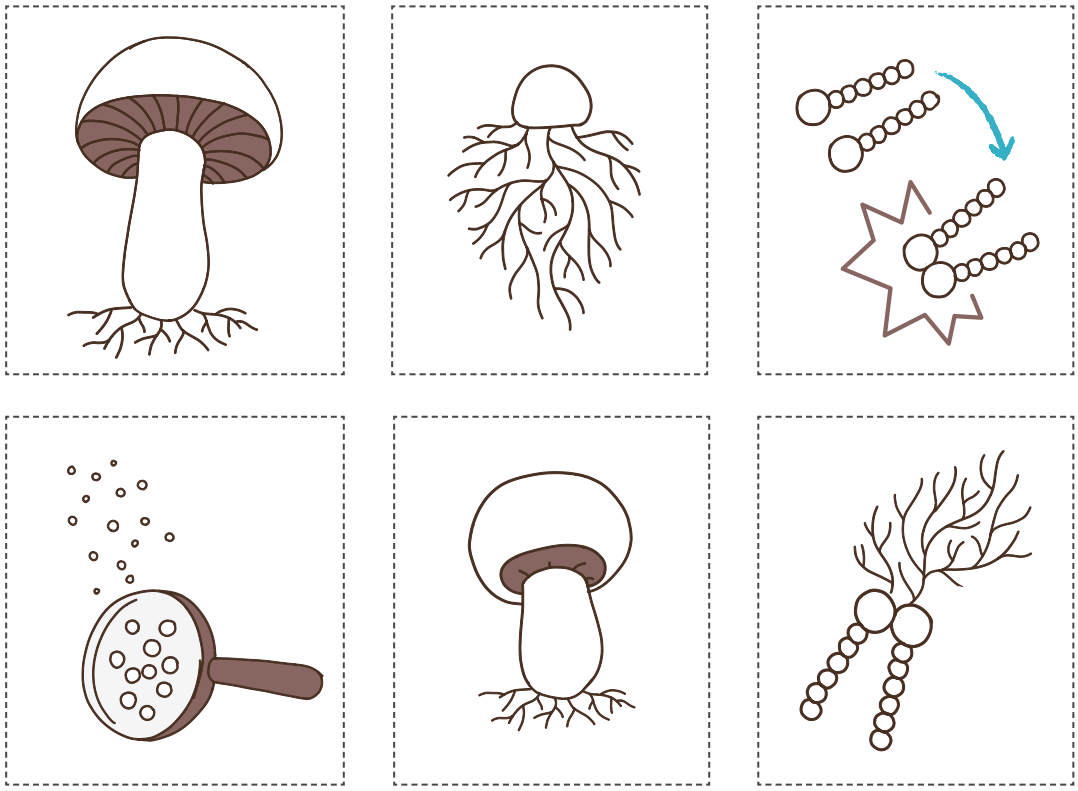

HYPHAL KNOT	**MUSHROOM**
GROW INTO HYPHAE AND MEET AND COMBINE	**PINHEAD**
SPORES RELEASED	**MYCELIUM**

This resource has been developed by:

Primary Industries Education Foundation Australia | www.primezone.edu.au primezone The place for all your food and fibre resources | AMGA Australian Mushroom Growers' Assoc. | Australian MUSHROOMS | Hort Innovation Strategic levy investment | MUSHROOM FUND

Making a Paper Plate Life Cycle

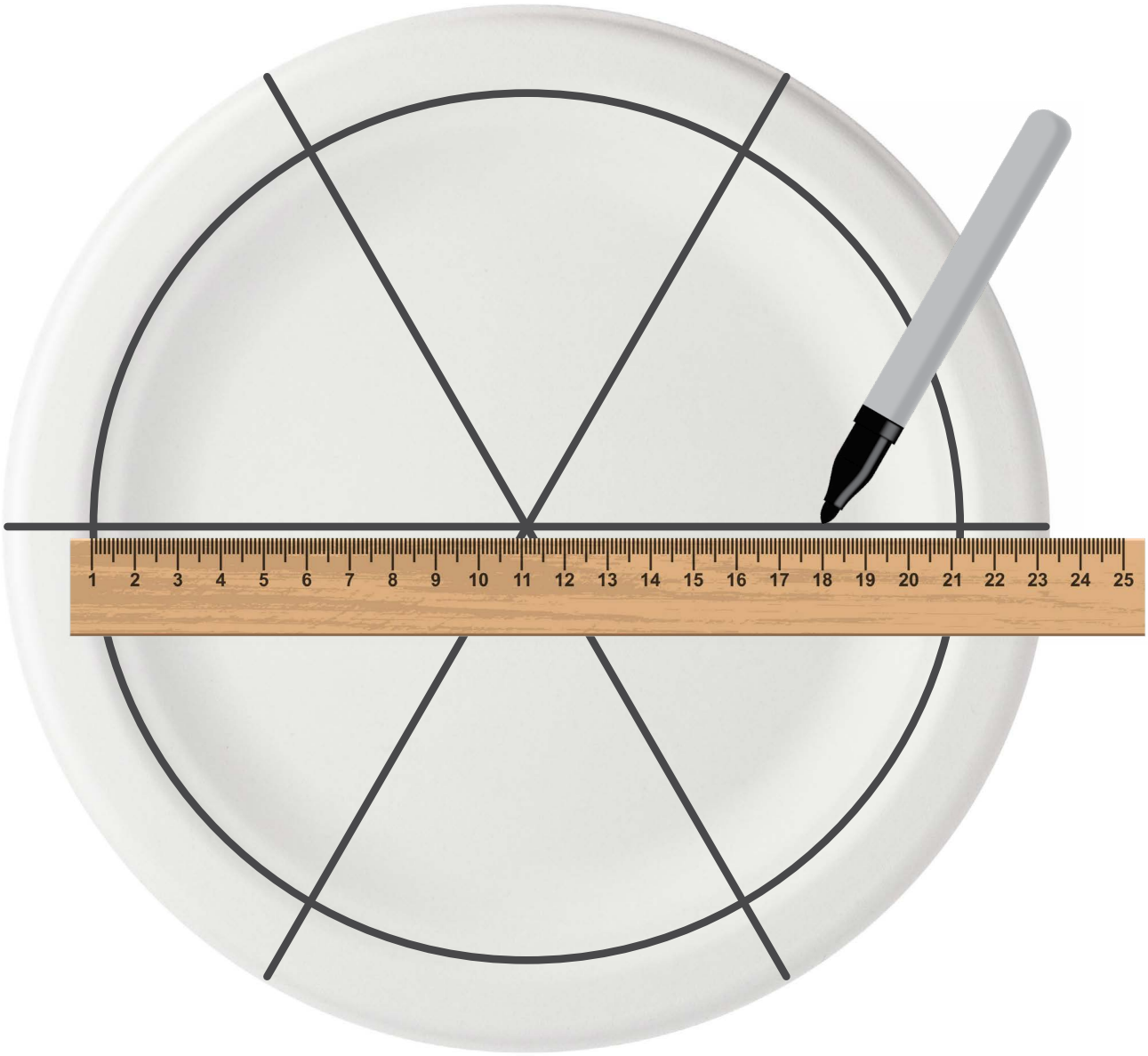

Step 1 – Use a ruler and a marker to divide the plate into six even segments as shown (three lines that cross), and a circle inside the outer edge.

This resource has been developed by:

Primary Industries Education Foundation Australia | www.primezone.edu.au primezone The place for all your food and fibre resources | AMGA Australian Mushroom Growers' Assoc. | Australian MUSHROOMS | Hort Innovation Strategic levy investment | MUSHROOM FUND

Step 2 – Use scissors to neatly cut the words from the supplied **label template**.

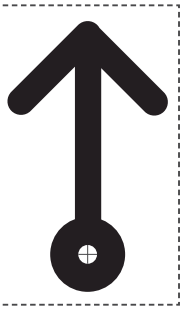

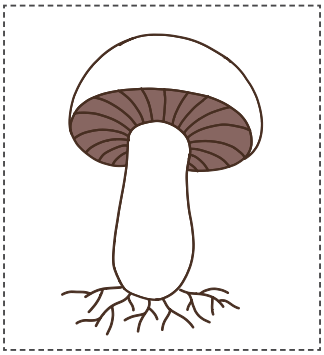

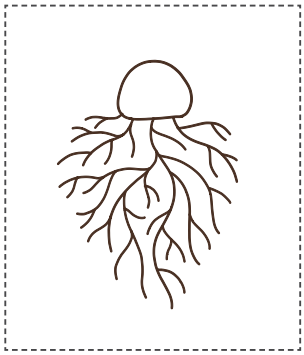

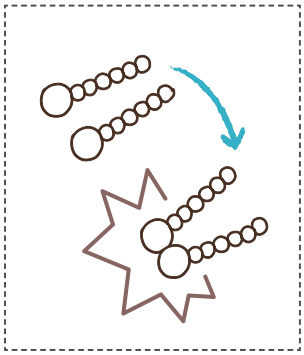

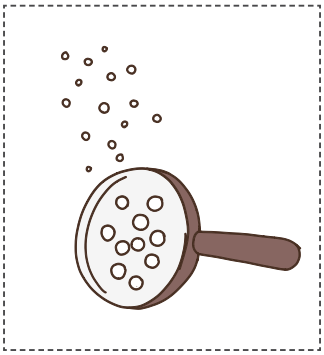

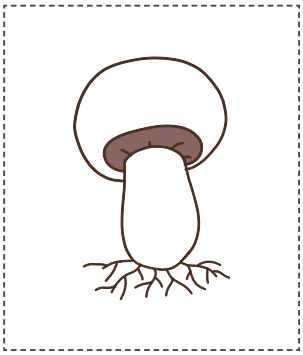

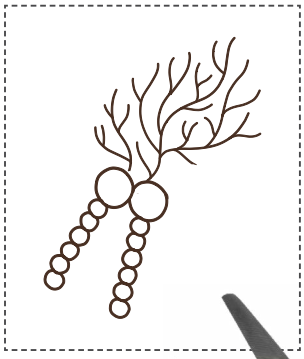

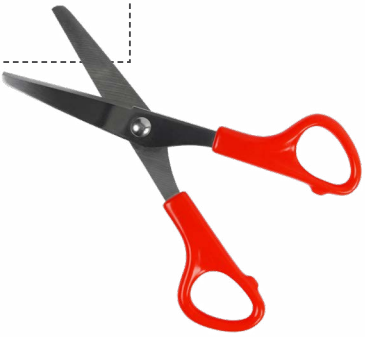

HYPHAL KNOT	**MUSHROOM**
GROW INTO HYPHAE AND MEET AND COMBINE	**PINHEAD**
SPORES RELEASED	**MYCELIUM**

This resource has been developed by:

Primary Industries Education Foundation Australia | www.primezone.edu.au primezone The place for all your food and fibre resources | AMGA Australian Mushroom Growers' Assoc. | Australian MUSHROOMS | Hort Innovation Strategic levy investment | MUSHROOM FUND

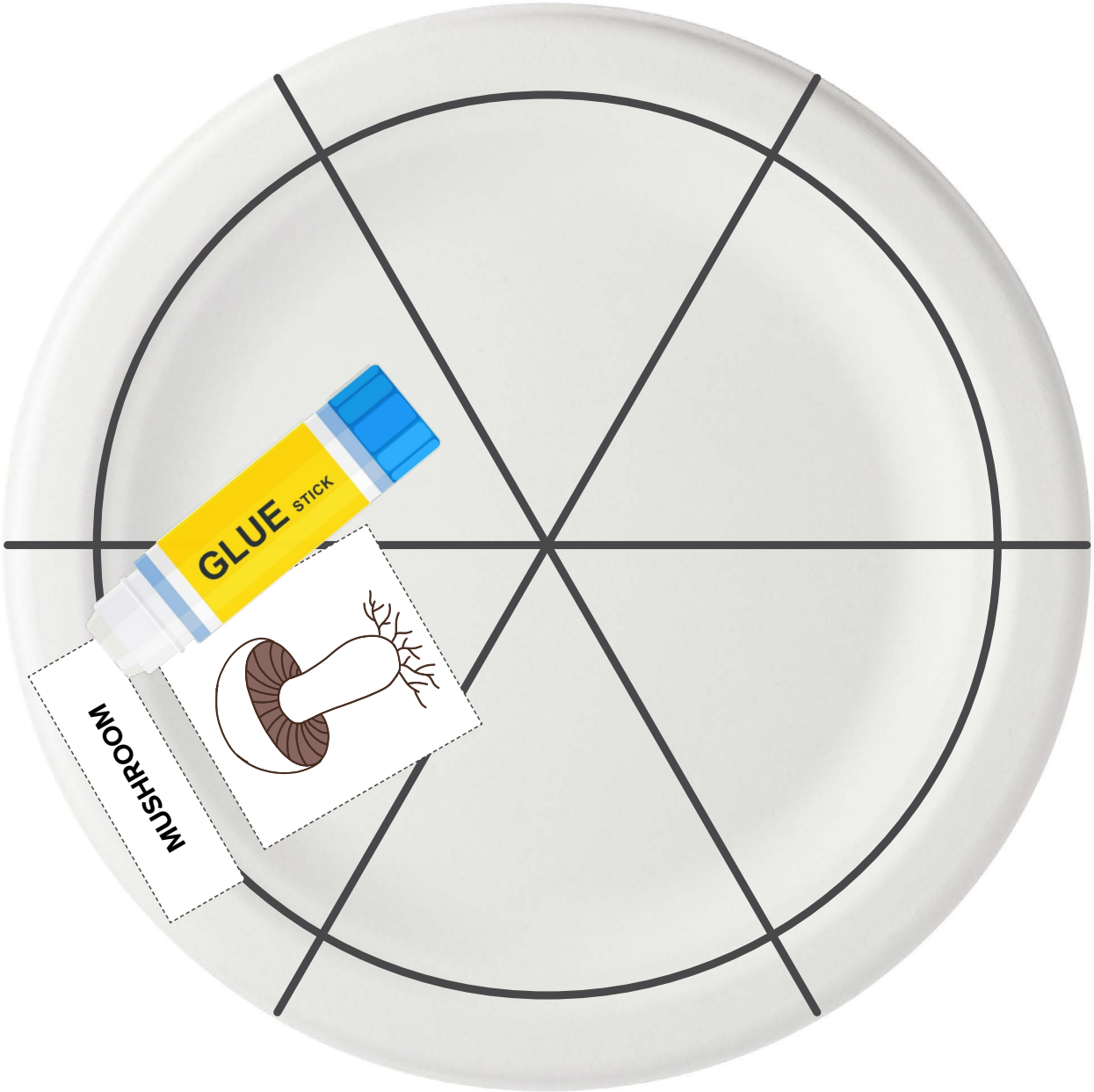

Step 3 – On the paper plate, paste the names of the cycle phases into the six outer spaces as shown below.

This resource has been developed by:

Primary Industries Education Foundation Australia | www.primezone.edu.au primezone The place for all your food and fibre resources | AMGA Australian Mushroom Growers' Assoc. | Australian MUSHROOMS | Hort Innovation Strategic levy investment | MUSHROOM FUND

Step 4 – Paste the life cycle images into the correct segments.

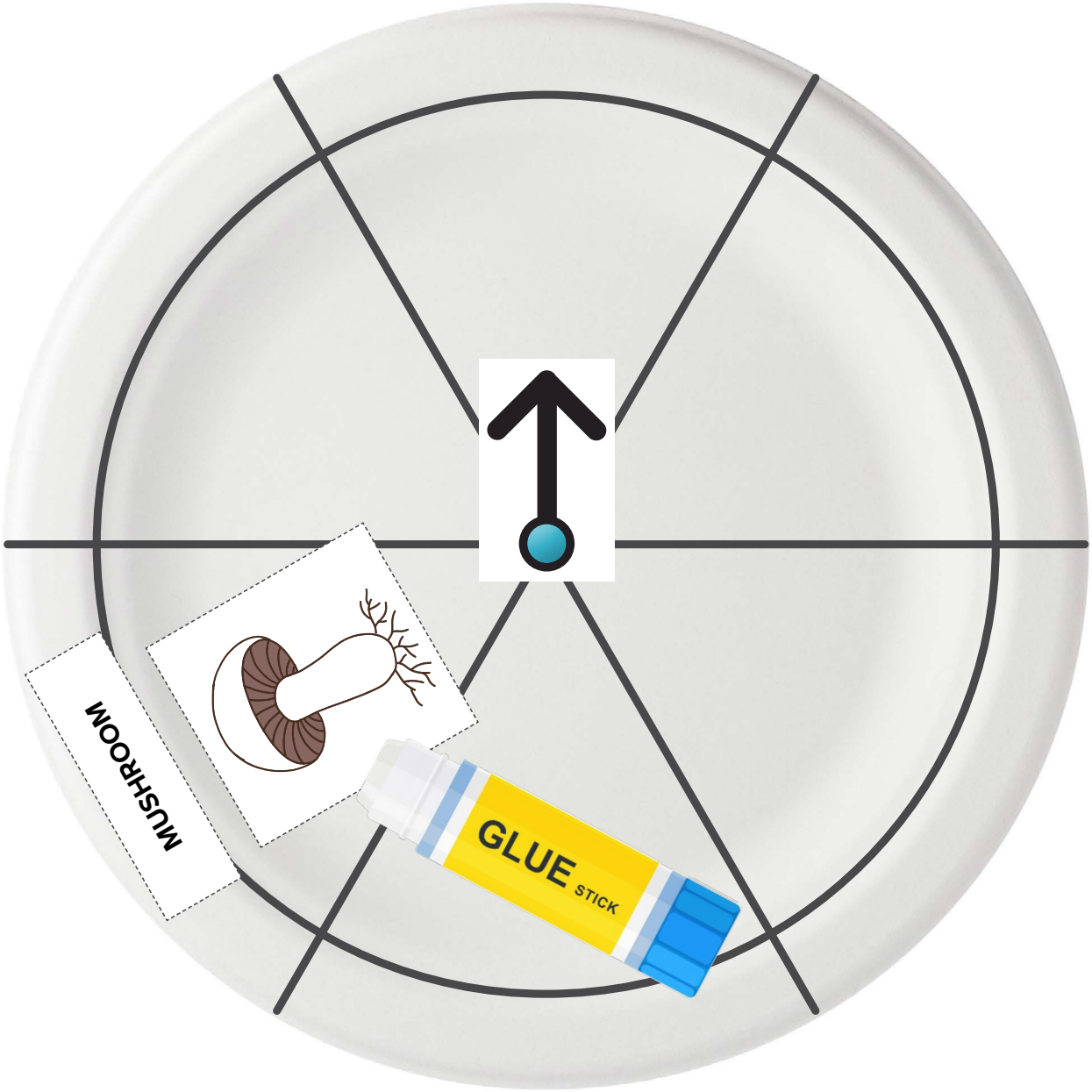

Step 5 – Finally, secure the arrow with a paper fastener so that it can turn.

This resource has been developed by:

Primary Industries Education Foundation Australia | www.primezone.edu.au primezone The place for all your food and fibre resources | AMGA Australian Mushroom Growers' Assoc. | Australian MUSHROOMS | Hort Innovation Strategic levy investment | MUSHROOM FUND

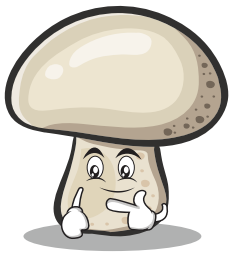

Mushroom Anatomy

Scan the QR code or click on the link to learn about mushroom anatomy. Complete a scientific diagram of a mushroom in the space below.

- **Exploring Fungi Unit** https://www.aaee.org.au/wp-content/uploads/2020/06/Exploring-Fungi-Resources-8_13.pdf

When drawing scientifically, remember to:

- Only draw what you see
- Use a pencil
- Add a scale to your drawing
- No sketching or shading
- Include a title
- Add the Latin name of the specimen, underlined
- Add labels

This resource has been developed by:

Primary Industries Education Foundation Australia | www.primezone.edu.au primezone The place for all your food and fibre resources | AMGA Australian Mushroom Growers' Assoc. | Australian MUSHROOMS | Hort Innovation Strategic levy investment | MUSHROOM FUND

What are Fungi?

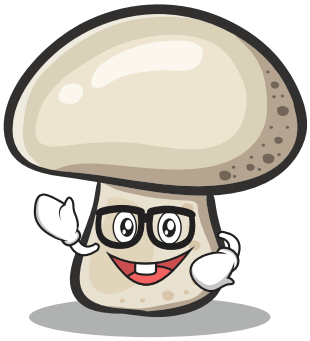

Use the Internet to find answers to the following questions:

1. Explain how fungi are heterotrophic/saprotrophic:

2. In what kind of forms can fungi exist?

3. What mechanisms do fungi use to reproduce?

4. Differentiate between hyphae, mycellium, and mushroom:

Hyphae

Mycellium

Mushroom

This resource has been developed by:

Primary Industries Education Foundation Australia | www.primezone.edu.au primezone The place for all your food and fibre resources | AMGA Australian Mushroom Growers' Assoc. | Australian MUSHROOMS | Hort Innovation Strategic levy investment | MUSHROOM FUND